Relative Height Comparisons 1 to 5

Write the inequality symbol.
Add dots to balance the equation.

Name:

Date:

Scan Me to watch the video

Greater than >

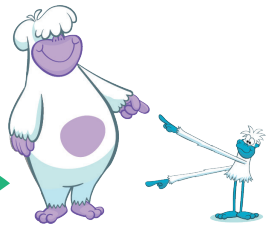

Equals =

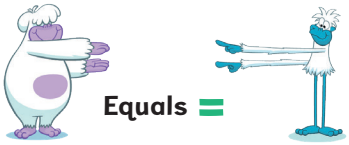

Lesser than <

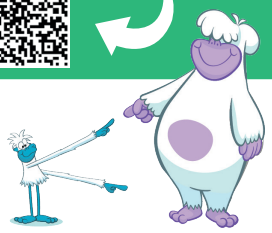

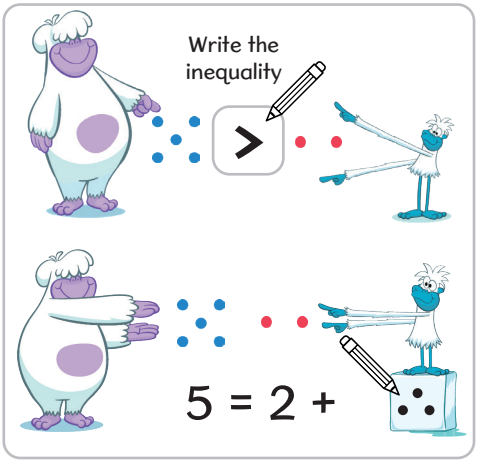

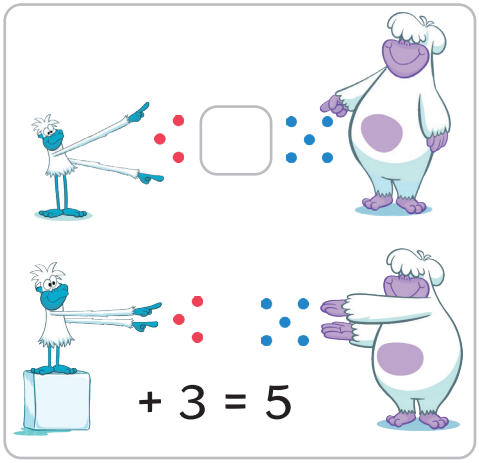

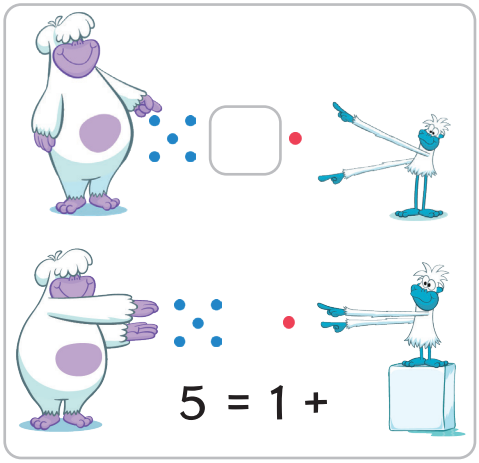

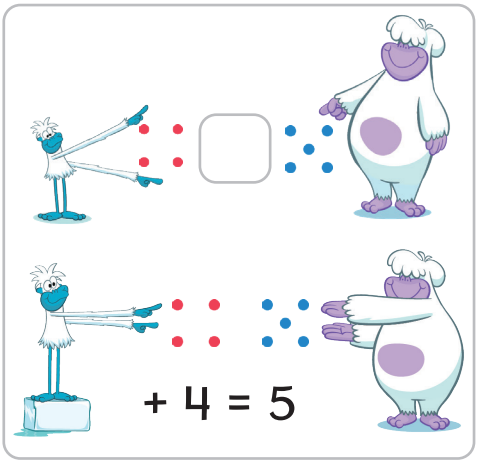

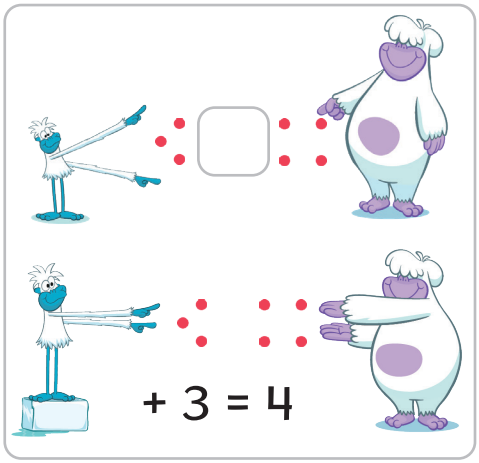

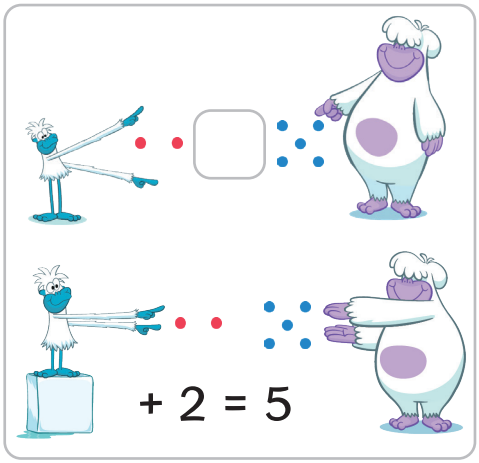

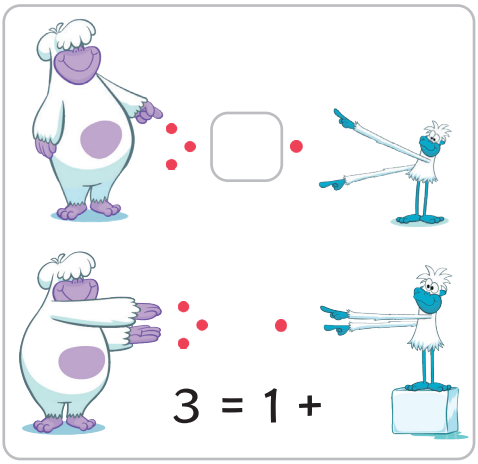

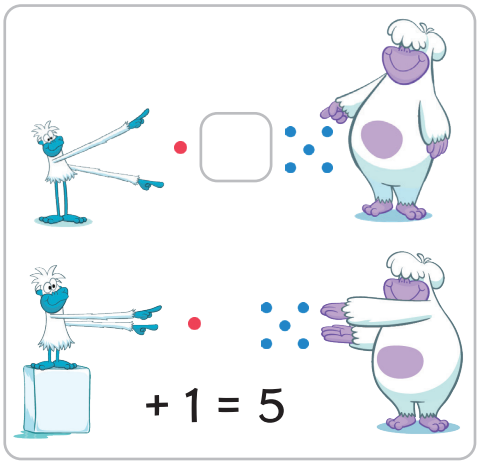

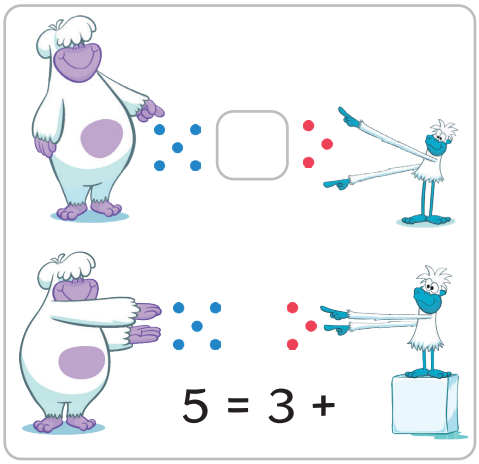

© Nessy.com

Relative Height Comparisons 1 to 6

Write the inequality symbol.
Add dots to balance the equation.

Name:

Date:

Scan Me to watch the video

Greater than >

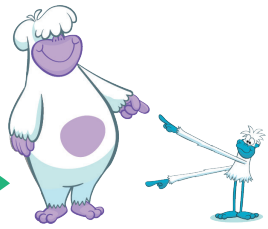

Equals =

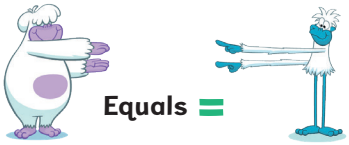

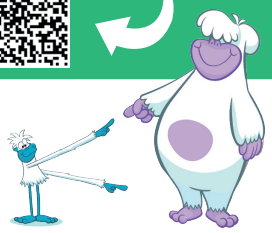

Lesser than <

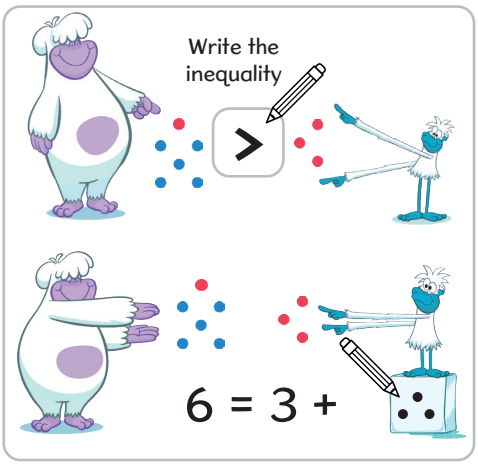

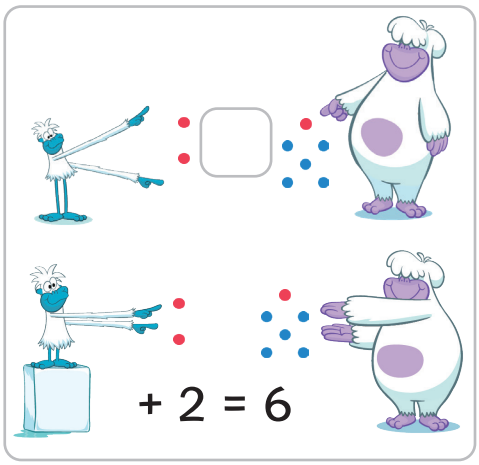

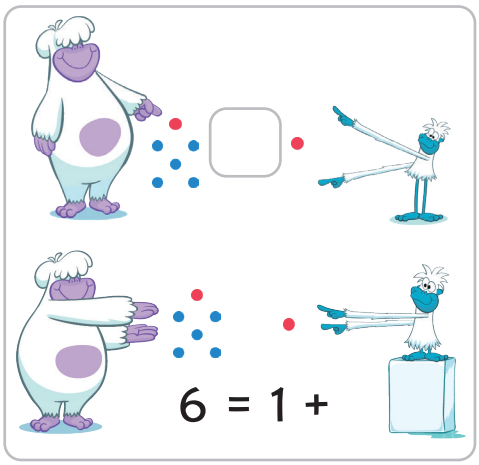

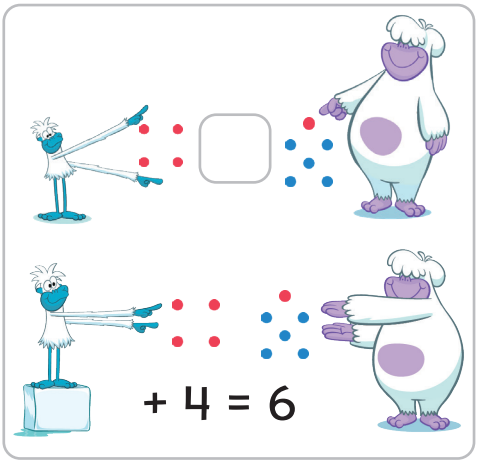

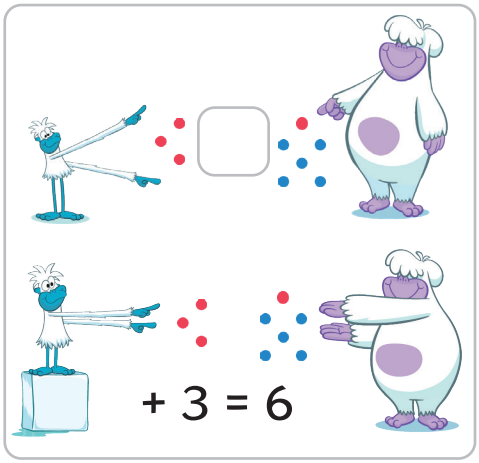

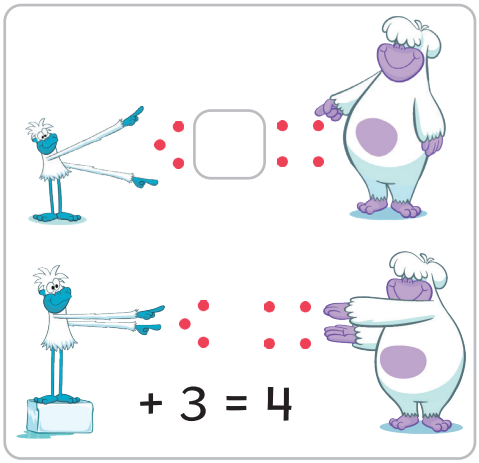

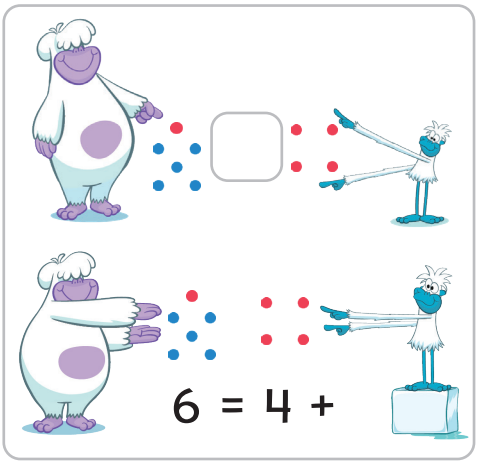

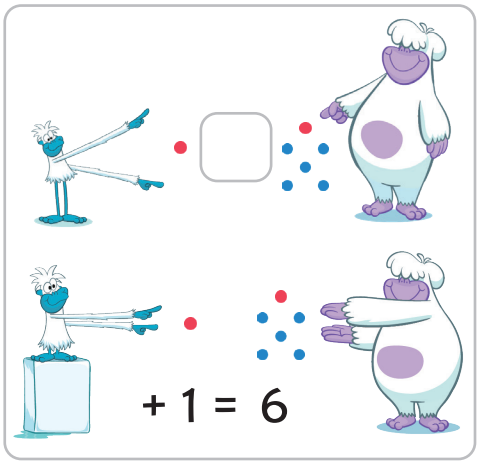

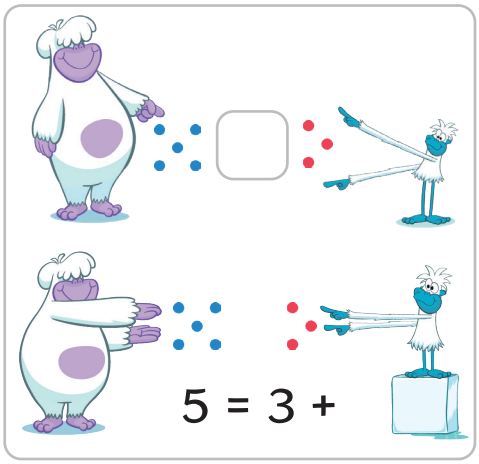

© Nessy.com

Relative Height Comparisons 1 to 7

Write the inequality symbol.
Add dots to balance the equation.

Name:

Date:

Scan Me to watch the video

Greater than >

Equals =

Lesser than <

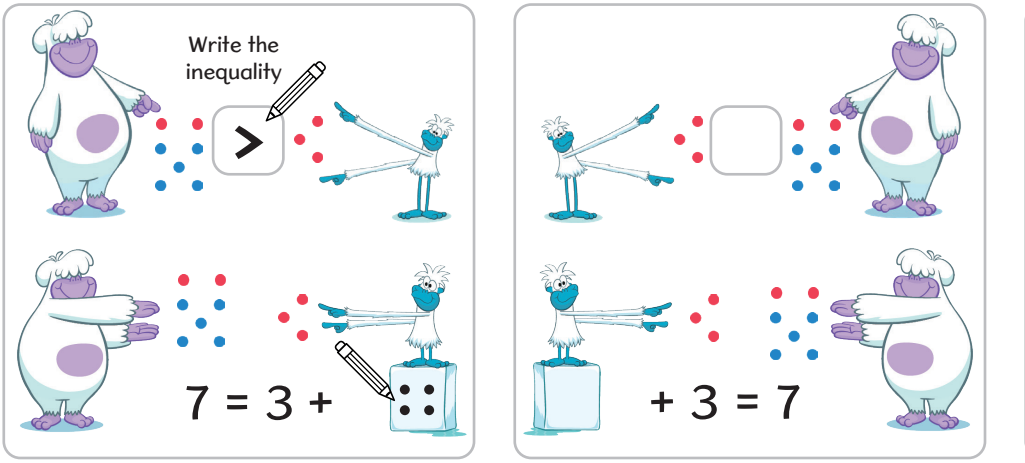

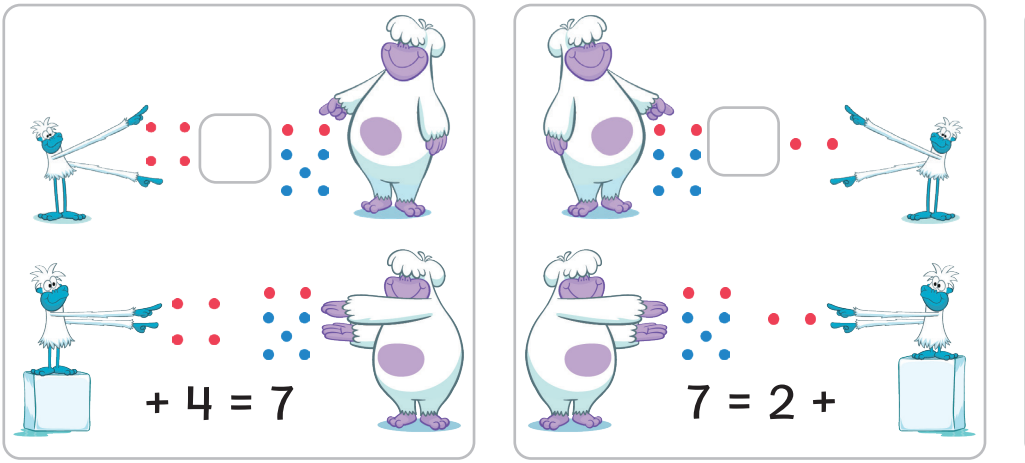

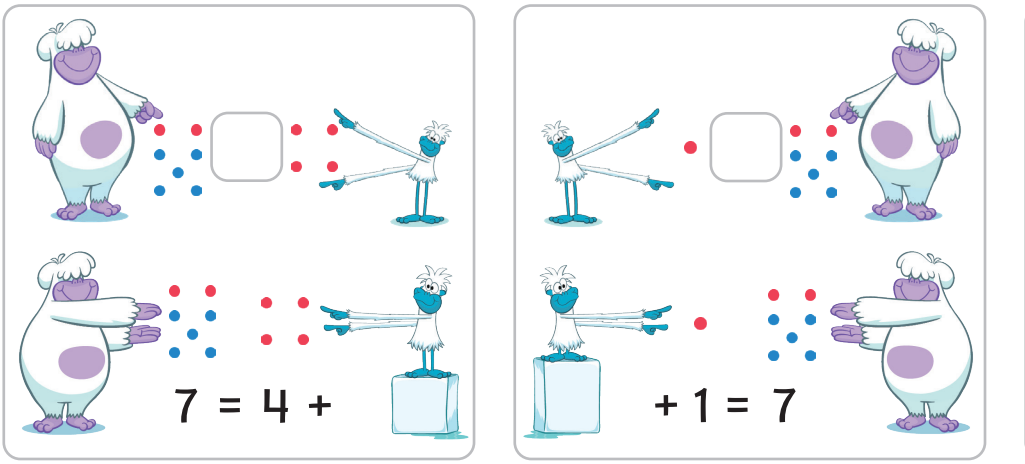

© Nessy.com

Relative Height Comparisons 1 to 8

Write the inequality symbol.
Add dots to balance the equation.

Name:

Date:

Scan Me to watch the video

Greater than >

Equals =

Lesser than <

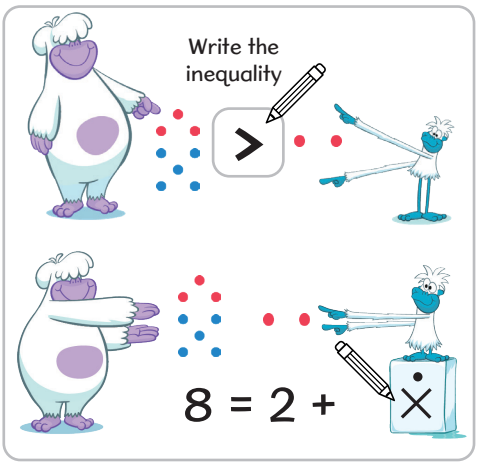

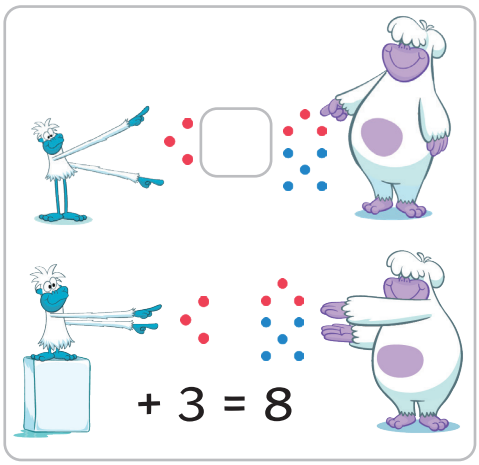

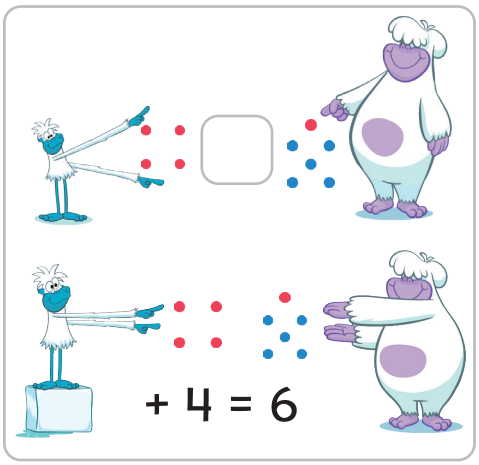

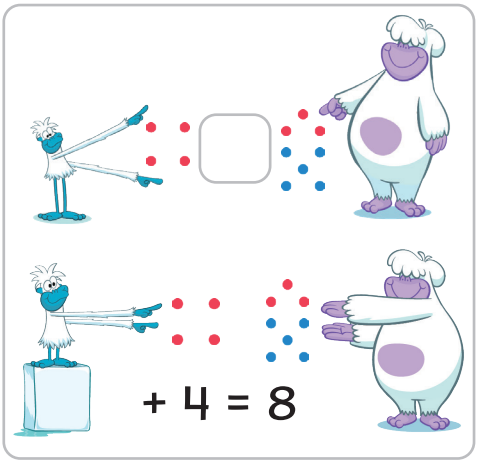

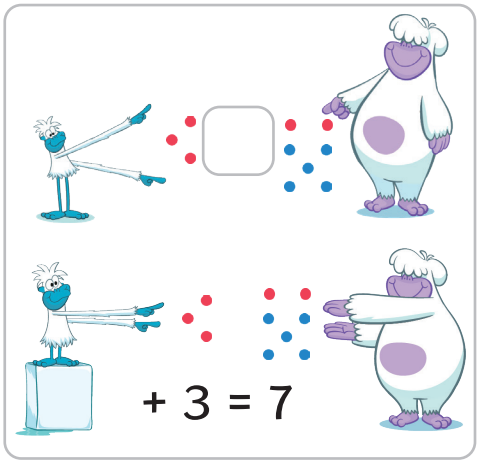

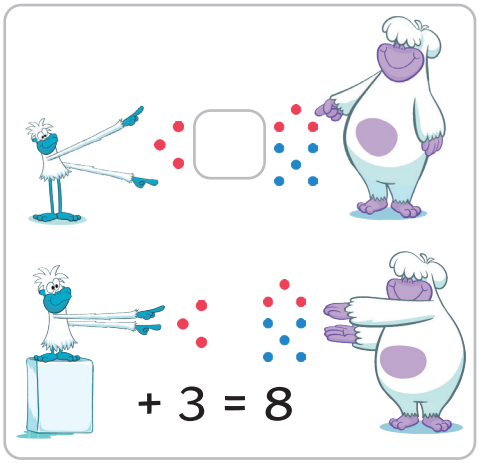

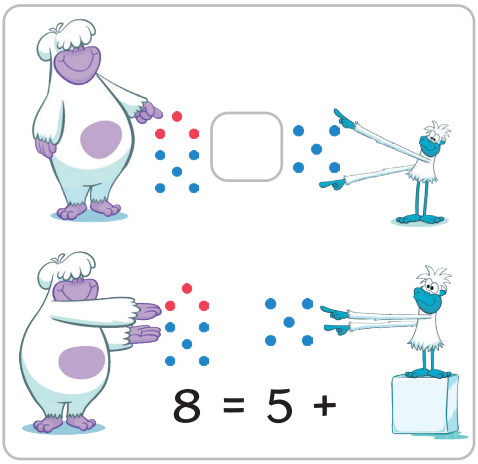

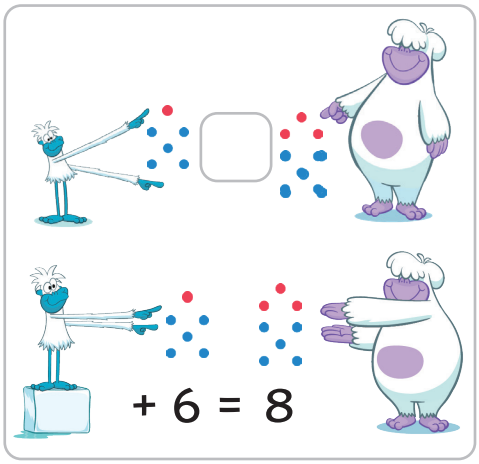

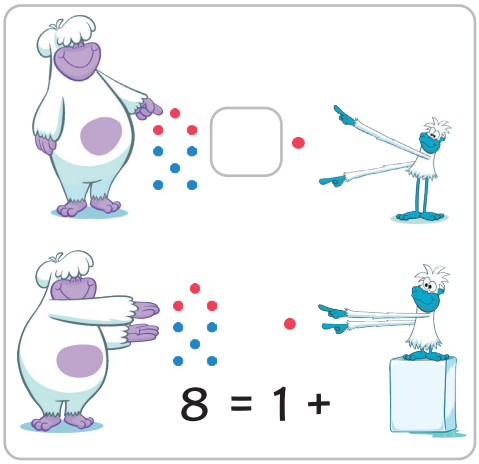

© Nessy.com

Relative Height Comparisons 1 to 9

Write the inequality symbol.
Add dots to balance the equation.

Name:

Date:

Scan Me to watch the video

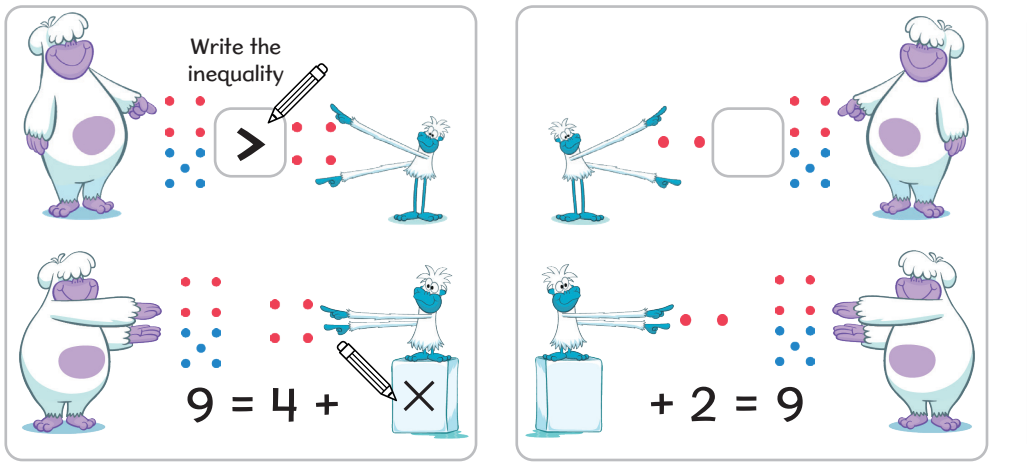

Greater than >

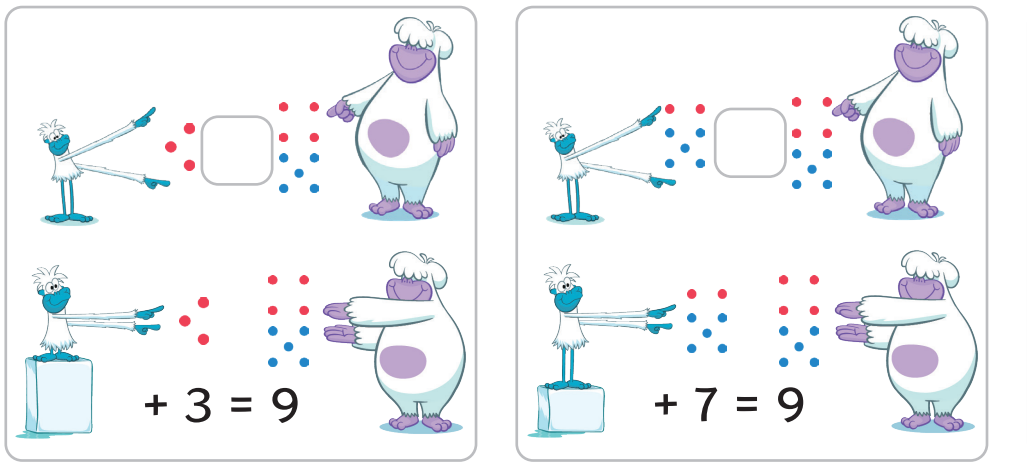

Equals =

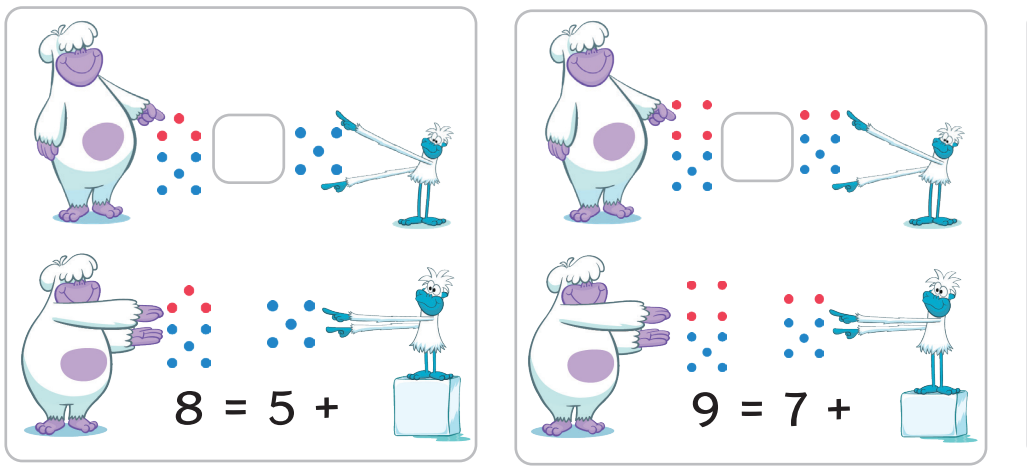

Lesser than <

© Nessy.com

Relative Height Comparisons 1 to 10

Write the inequality symbol.
Add dots to balance the equation.

Name:

Date:

Scan Me to watch the video

Greater than >

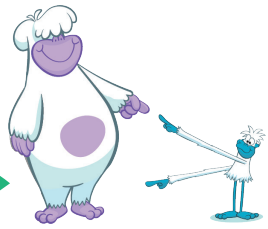

Equals =

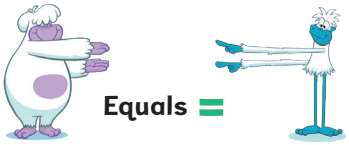

Lesser than <

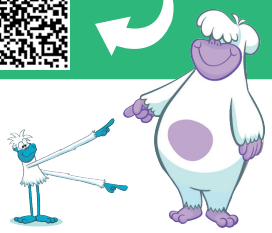

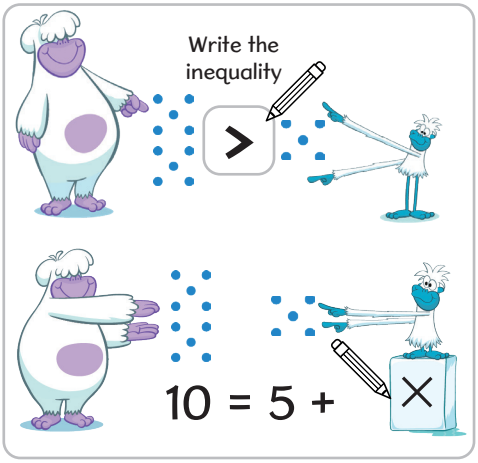

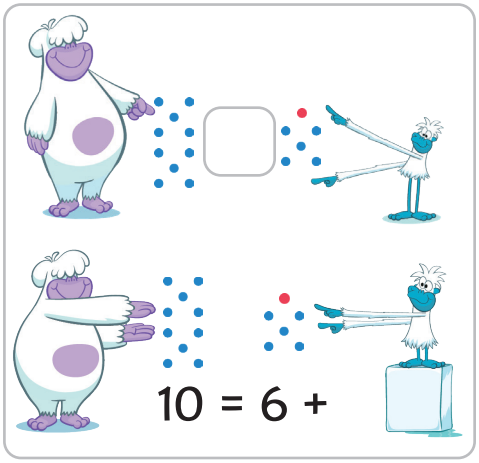

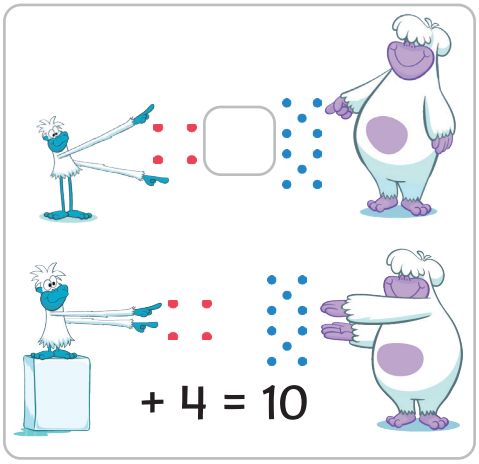

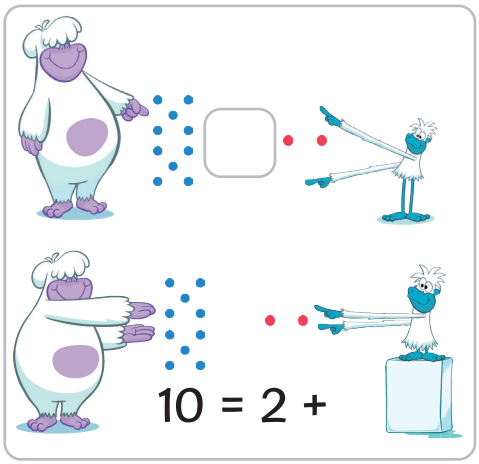

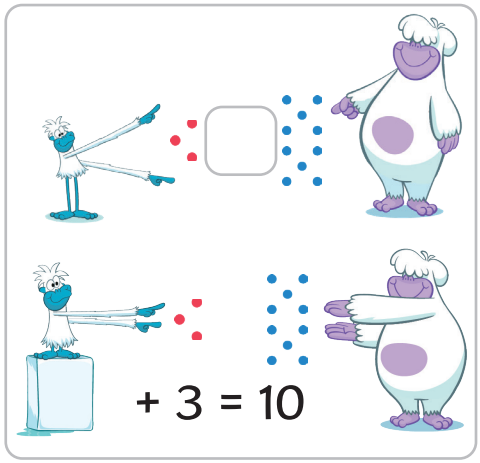

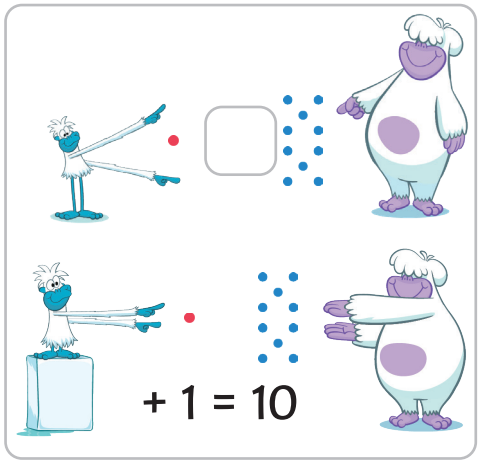

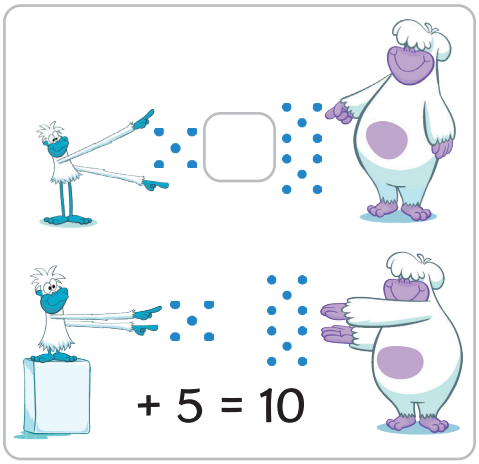

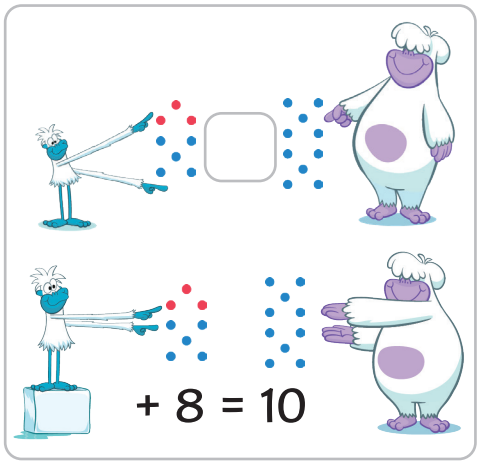

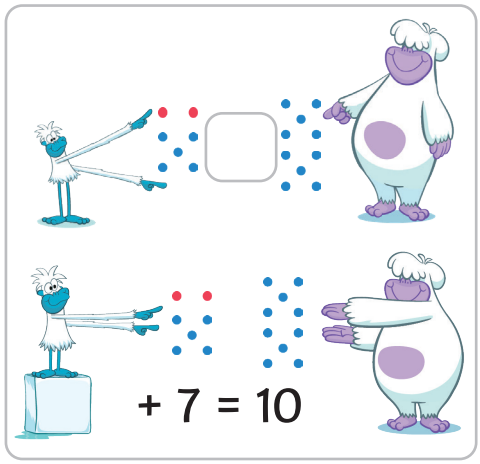

© Nessy.com

Answers

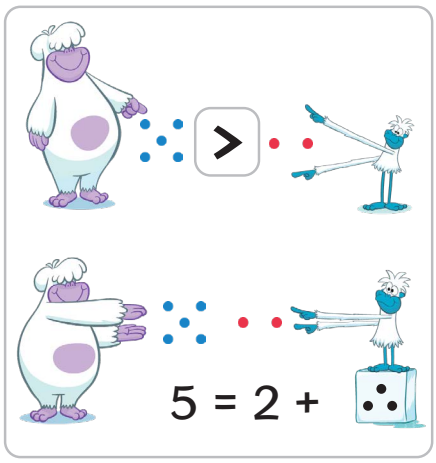

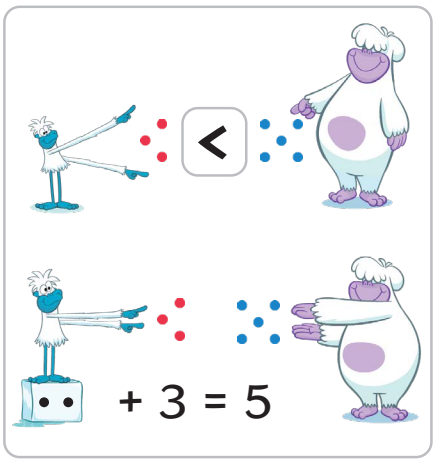

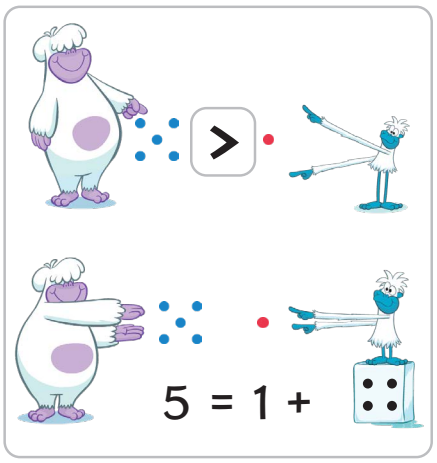

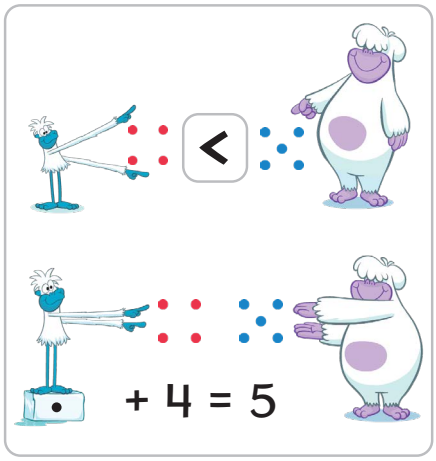

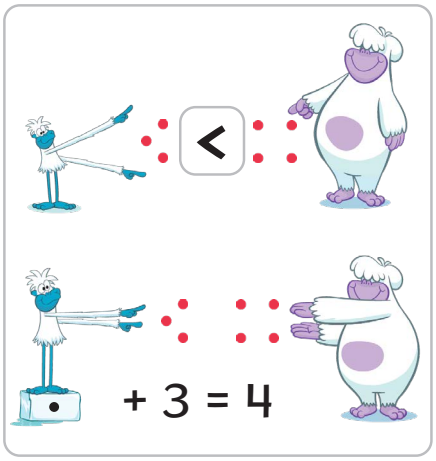

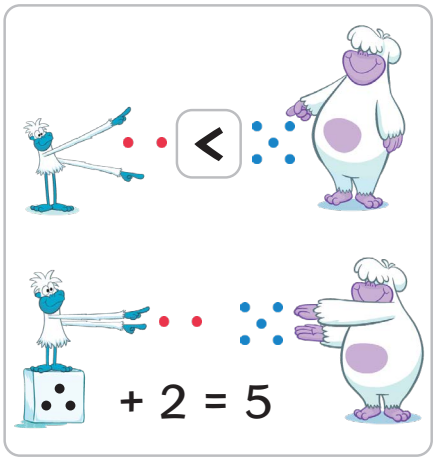

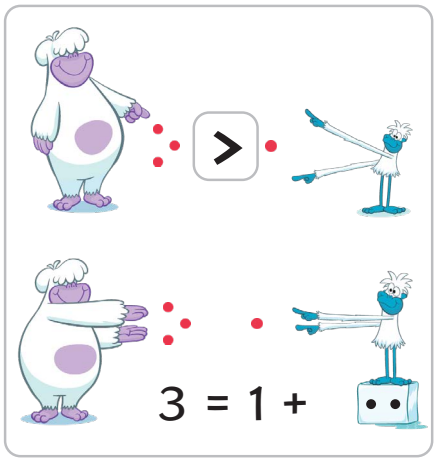

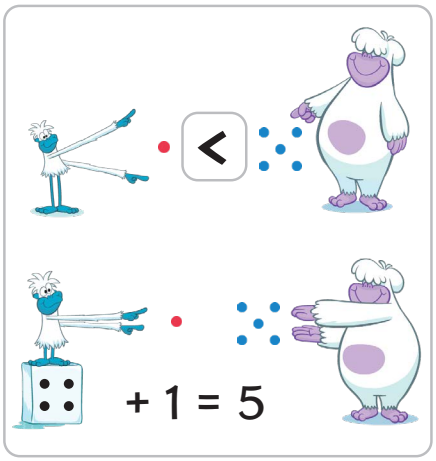

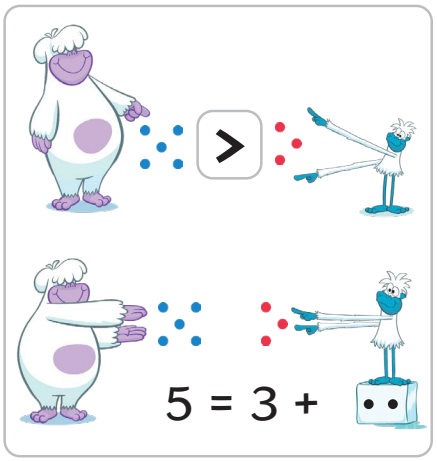

© Nessy.com

Answers

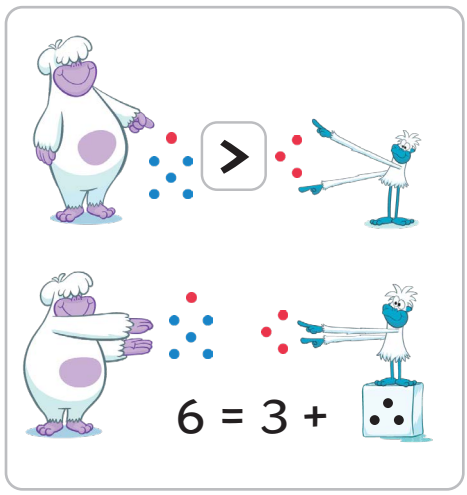

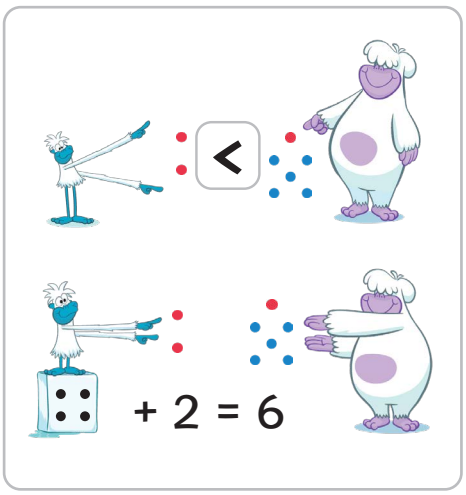

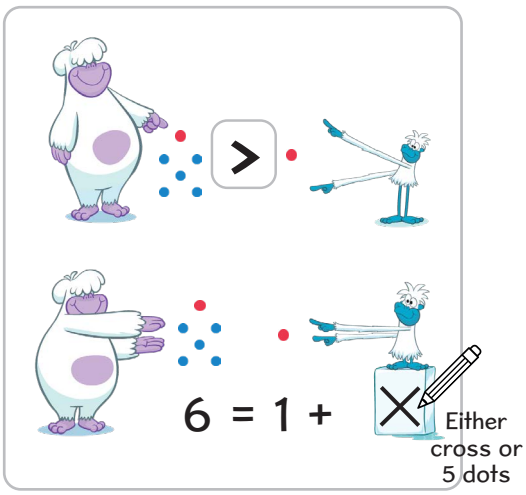

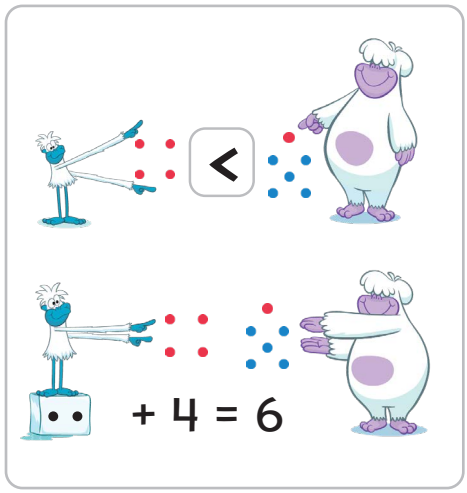

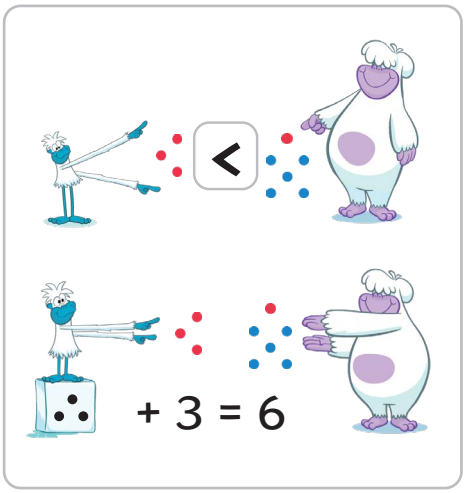

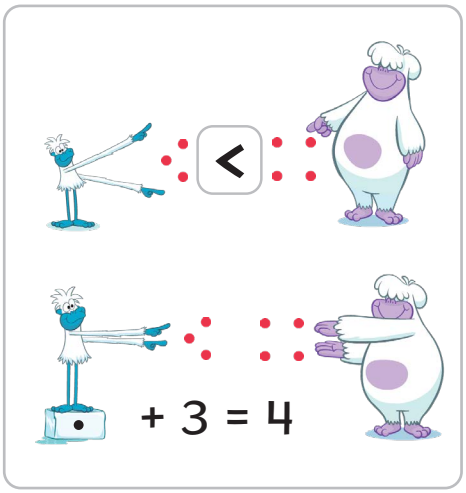

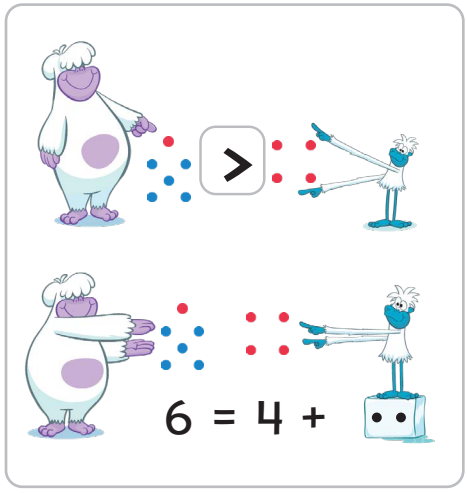

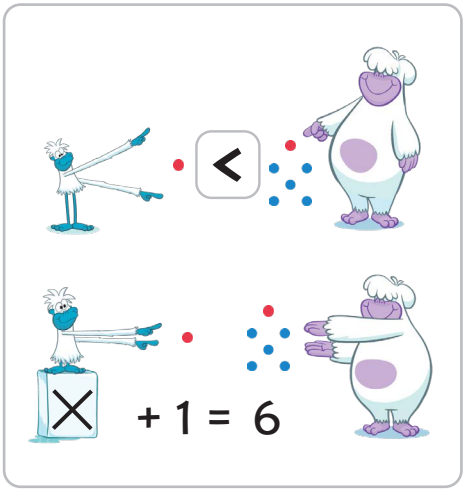

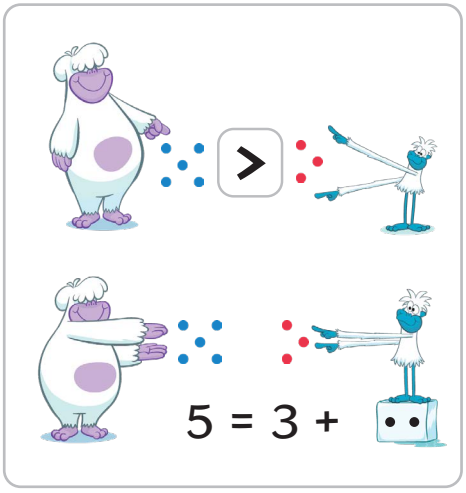

© Nessy.com

Answers

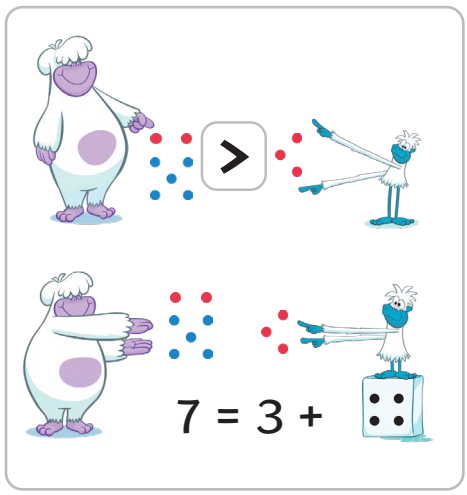

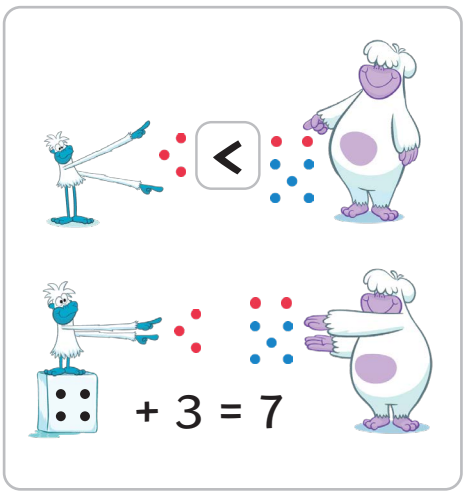

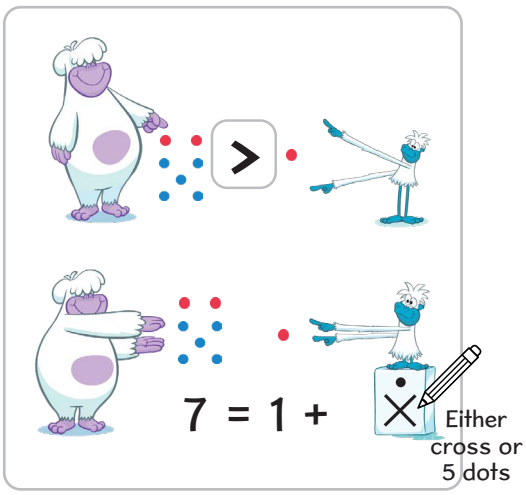

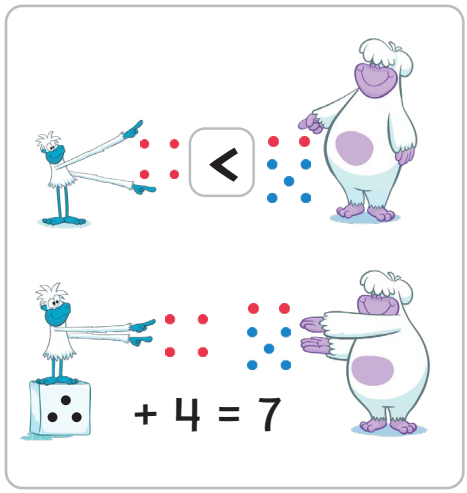

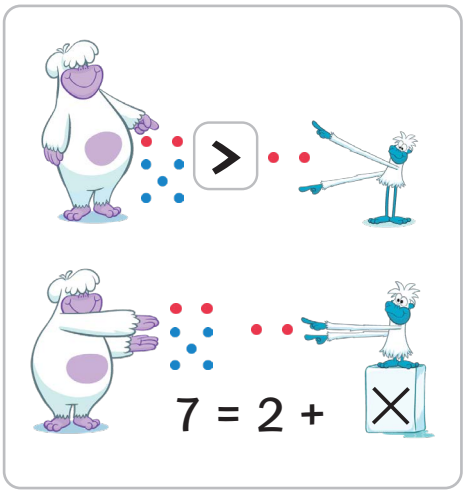

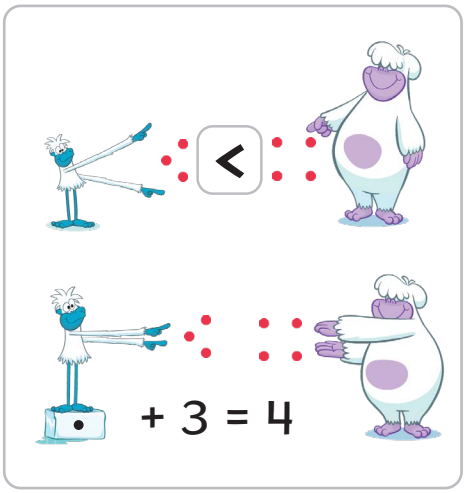

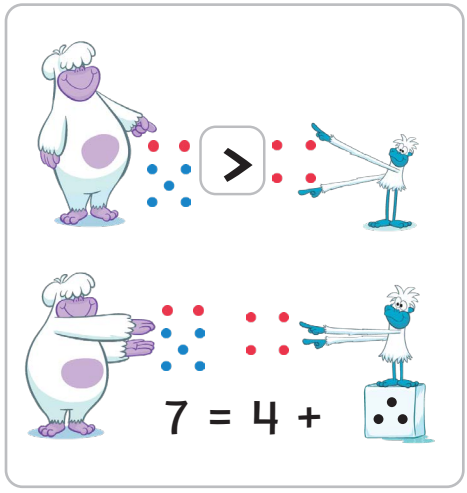

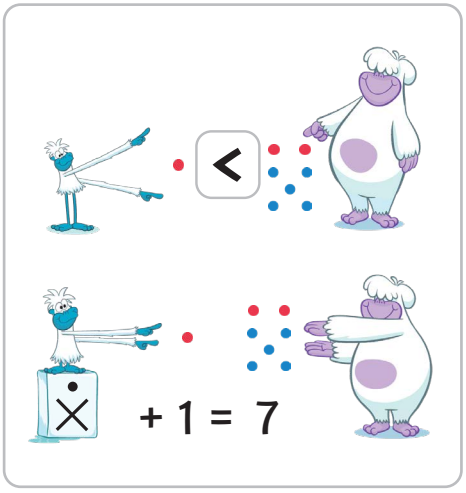

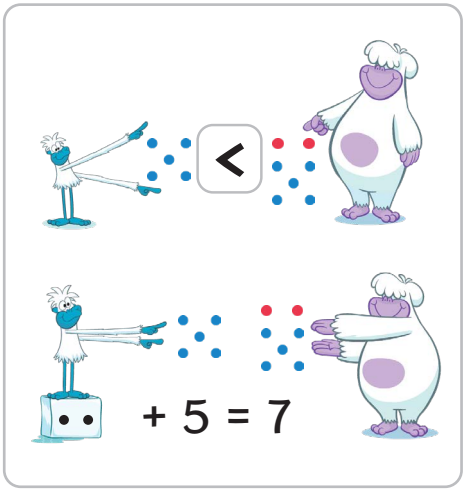

© Nessy.com

Answers

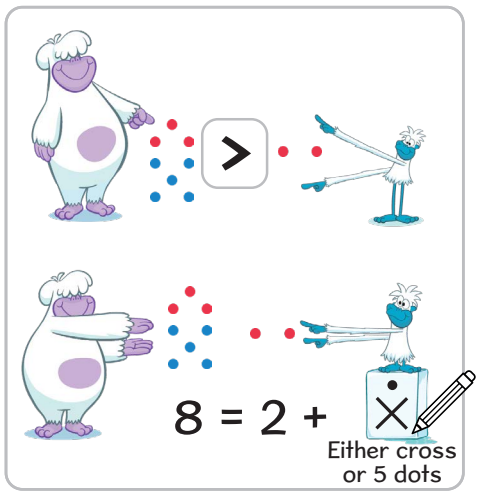

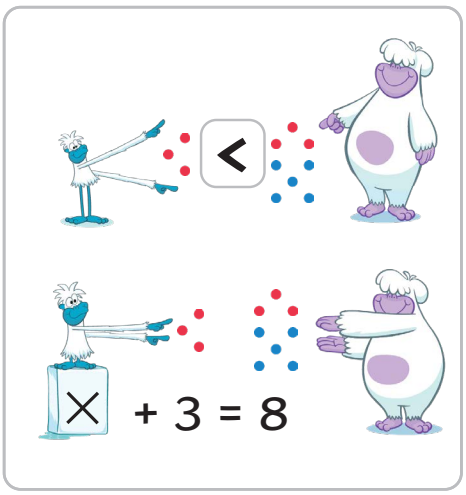

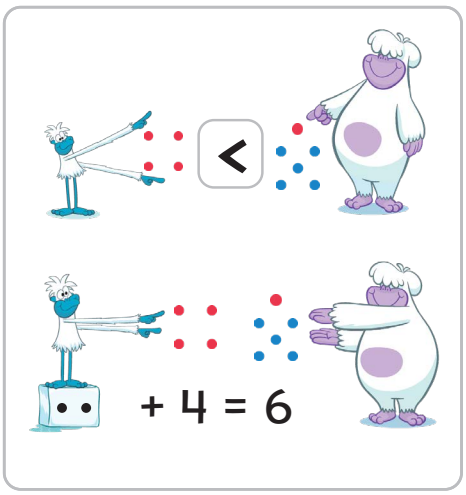

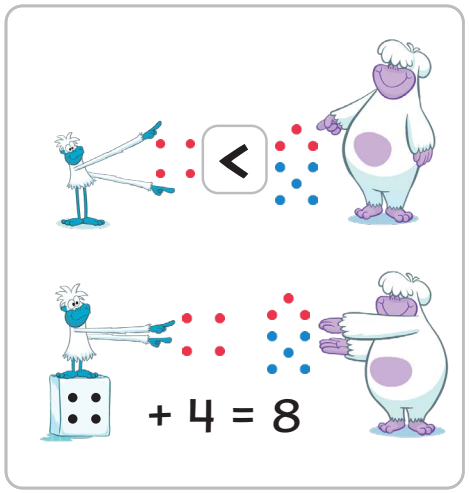

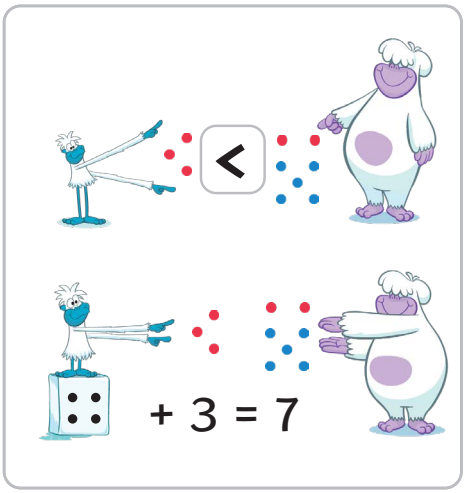

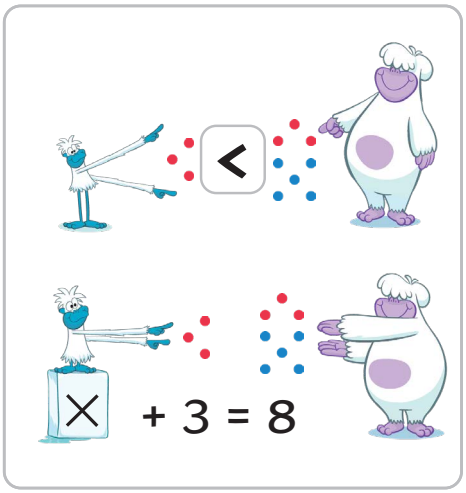

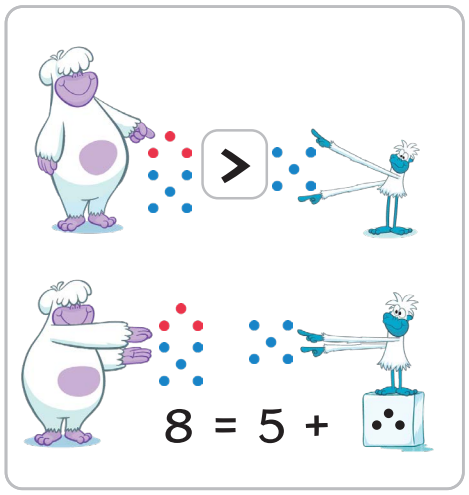

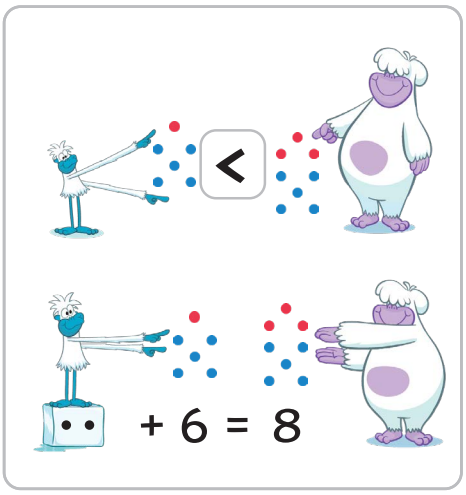

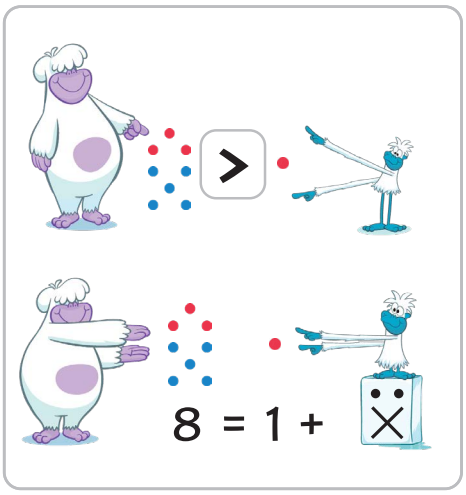

© Nessy.com

Answers

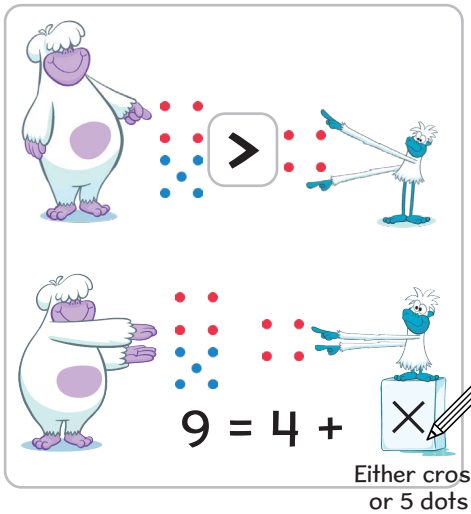

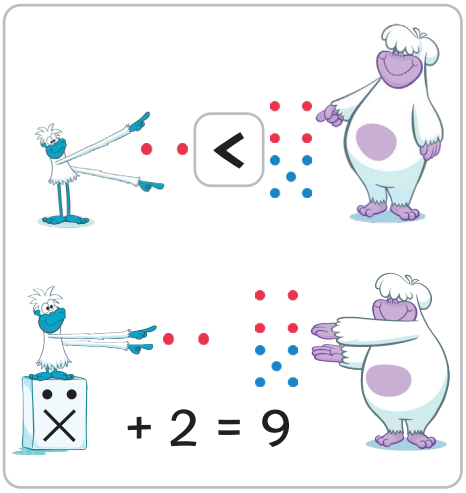

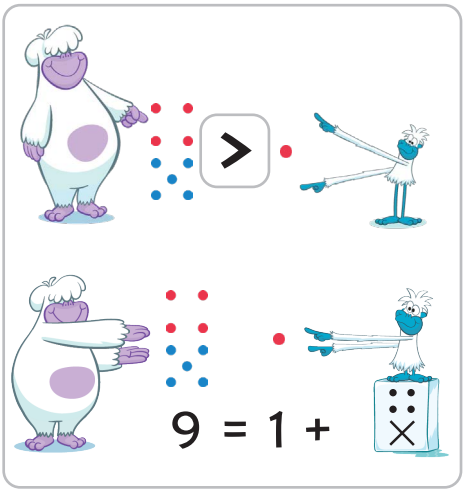

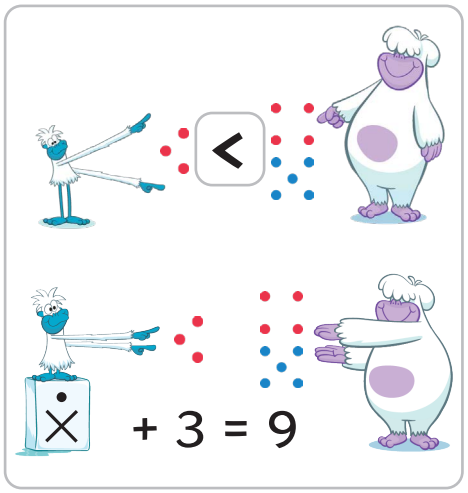

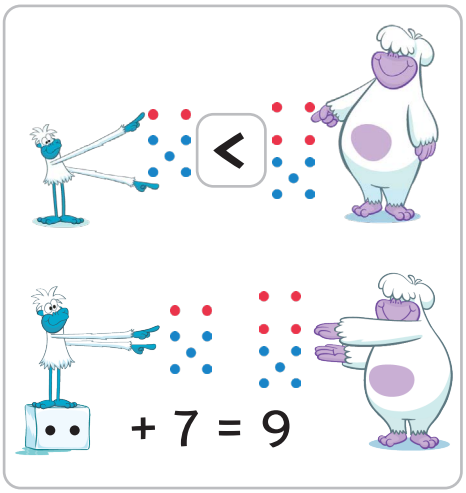

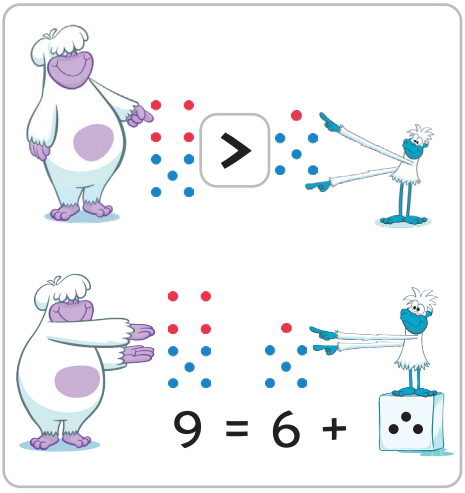

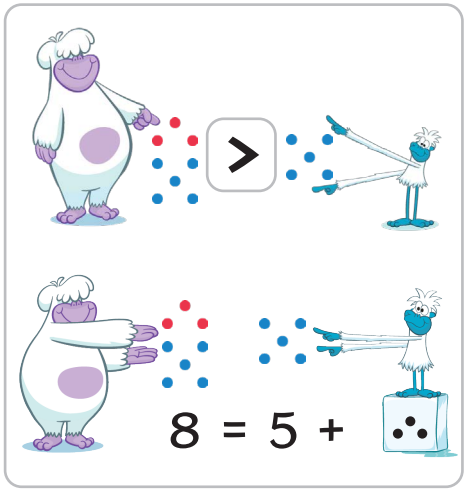

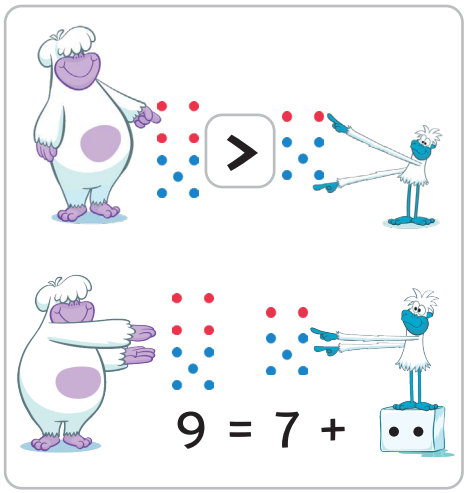

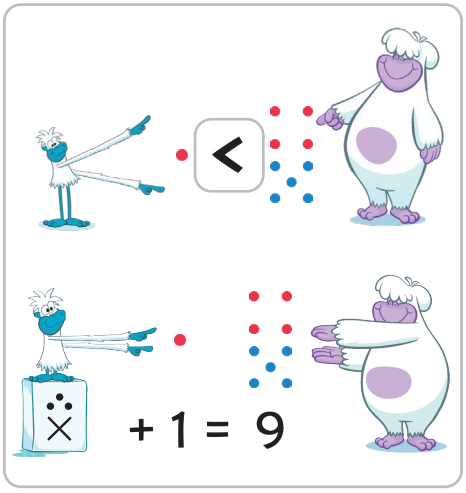

© Nessy.com

Answers

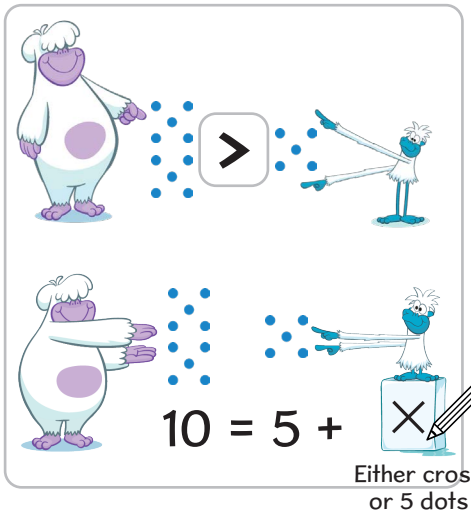

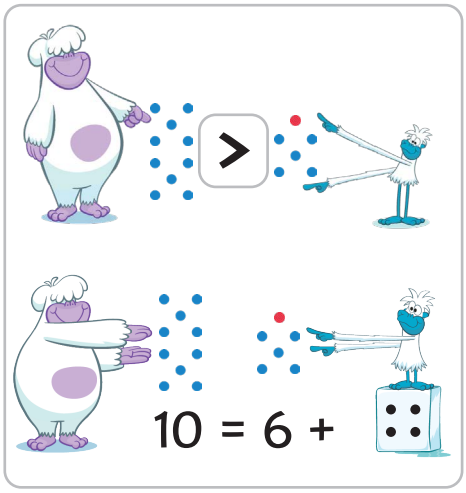

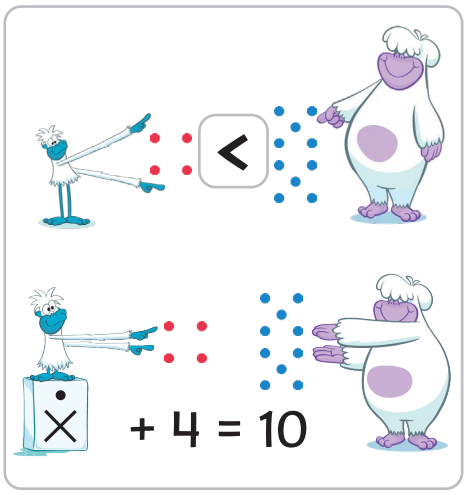

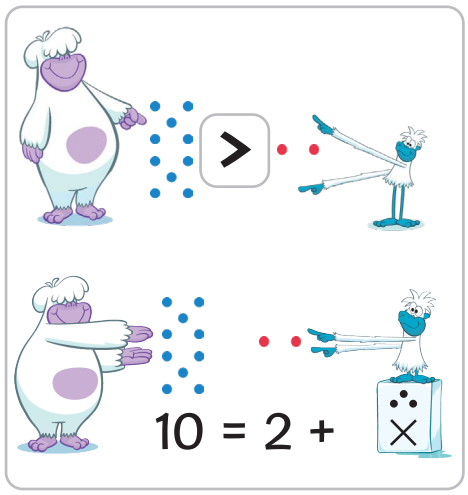

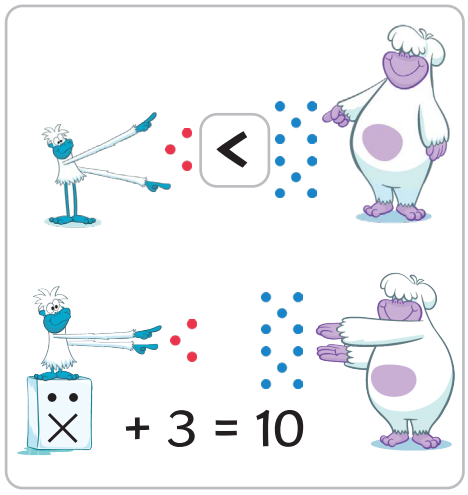

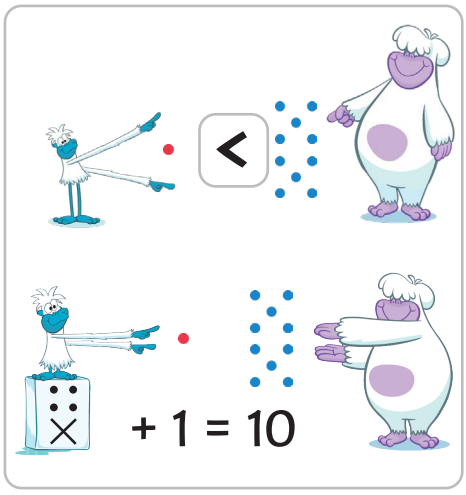

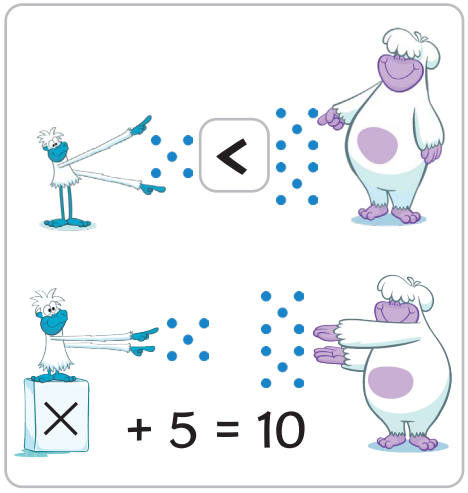

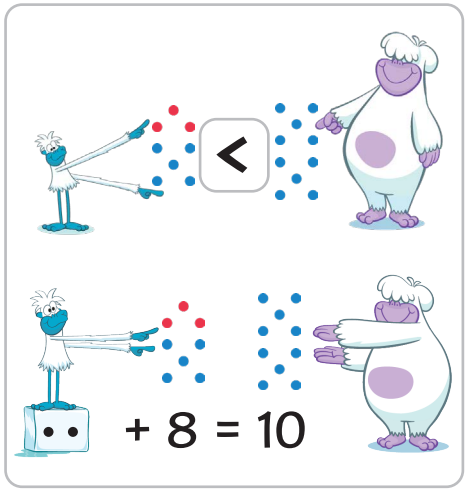

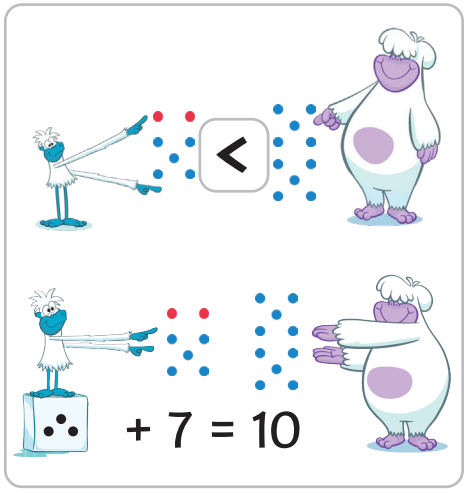

© Nessy.com